Name _____ Date _____

1. Match the clocks to the times on the right.

a. 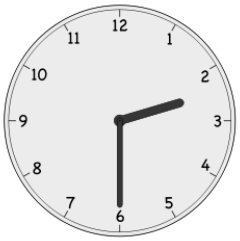

b. 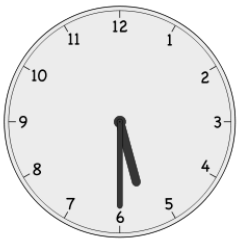

c. 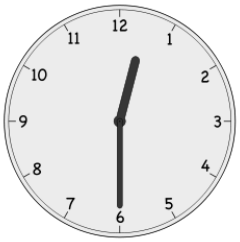

- Half past 5 o'clock
- 12:30
- 2:30
- Five thirty
- Half past 12 o'clock
- Two thirty

2. Draw the minute hand so the clock shows the time written above it.

a.

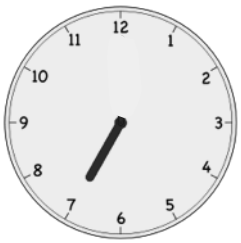

7 o'clock

b. 8 o'clock

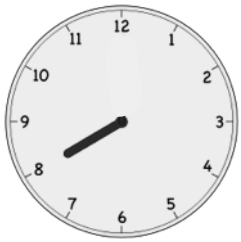

c. 7:30

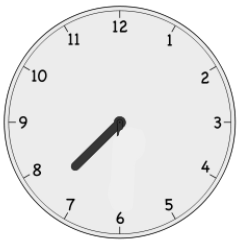

d. 1:30

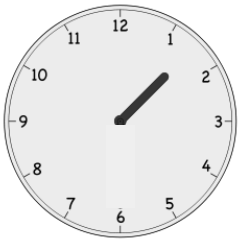

e. 2:30

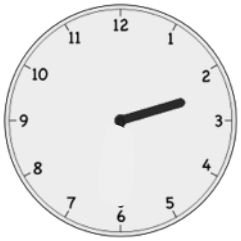

f.

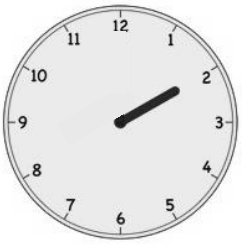

2 o'clock

This work is derived from Eureka Math ™ and licensed by Great Minds. ©2015-Great Minds. eureka math.org
This file derived from G1-M5-TE-1.3.0-06.2015
This work is licensed under a Creative Commons Attribution-NonCommercial-ShareAlike 3.0 Unported License.

3. Write the time shown on each clock. Complete problems like the first two examples.

a. 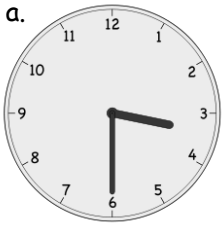 3:30	b. 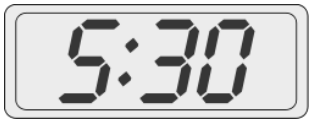 five thirty	c. 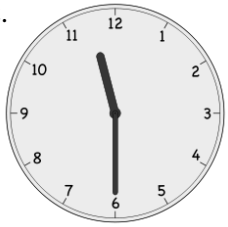 _____
d. 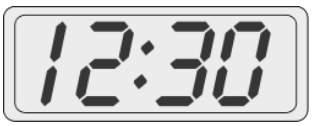 _____	e. 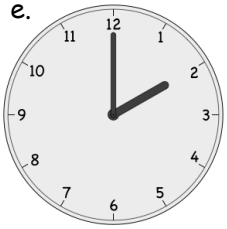 _____	f. 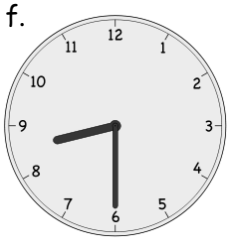 _____
g. 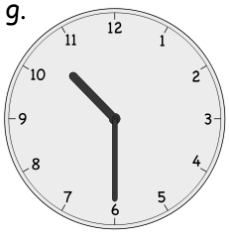 _____	h. 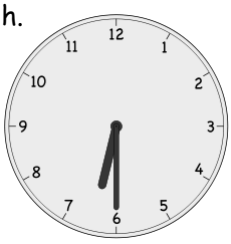 _____	i. 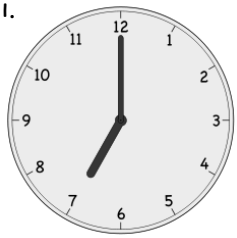 _____
j. 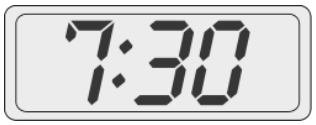 _____	k. 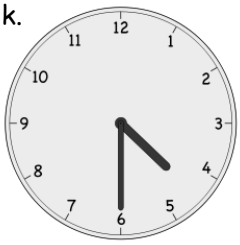 _____	l. 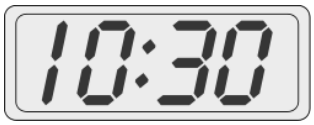 _____

4. Circle the clock that shows half past 12 o'clock.

a. 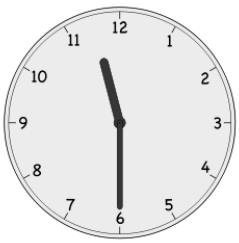

b. 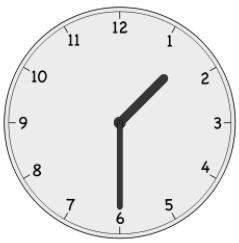

c. 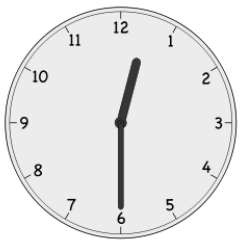

This work is derived from Eureka Math ™ and licensed by Great Minds. ©2015-Great Minds. eureka math.org
This file derived from G1-M5-TE-1.3.0-06.2015
This work is licensed under a Creative Commons Attribution-NonCommercial-ShareAlike 3.0 Unported License.