Name _____ Date _____

Fill in the blanks.

1.

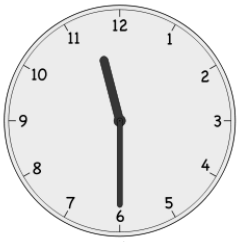
A

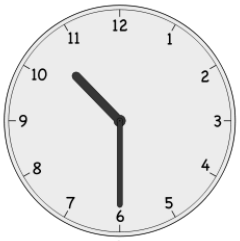
B

Clock _____ shows half past eleven.

2.

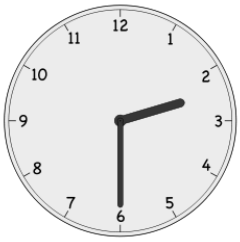
A

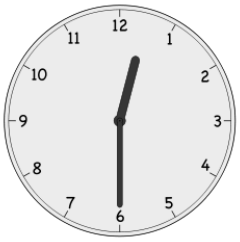
B

Clock _____ shows half past two.

3.

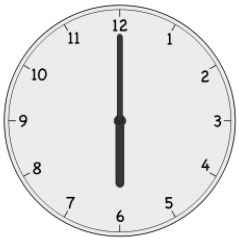
A

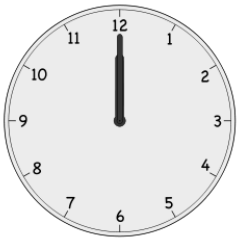
B

Clock _____ shows 6 o'clock.

4.

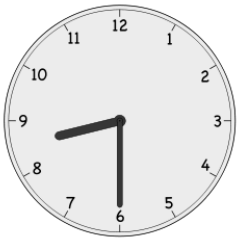
A

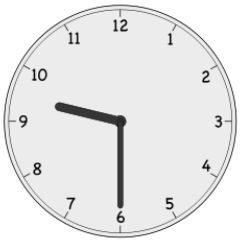
B

Clock _____ shows 9:30.

5.

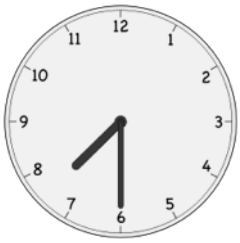
A

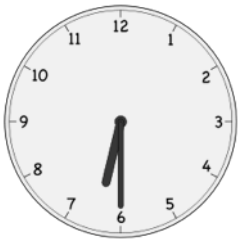
B

Clock _____ shows half past six.

This work is derived from Eureka Math ™ and licensed by Great Minds. ©2015-Great Minds. eureka math.org
This file derived from G1-M5-TE-1.3.0-06.2015

This work is licensed under a Creative Commons Attribution-NonCommercial-ShareAlike 3.0 Unported License.

6. Match the clocks.

a. 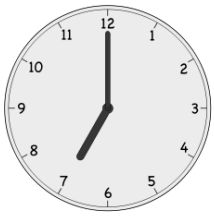

half past 7

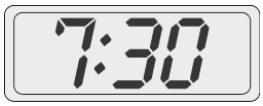

b. 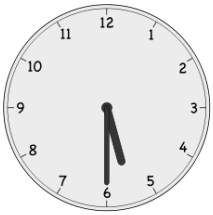

half past 1

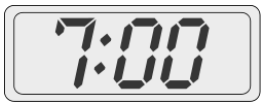

c. 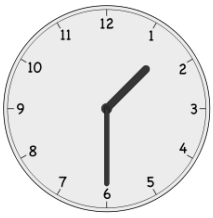

7 o'clock

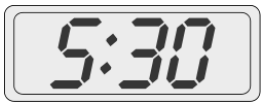

d. 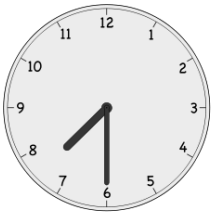

half past 5

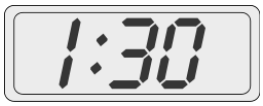

7. Draw the minute and hour hands on the clocks.

a. 3:30

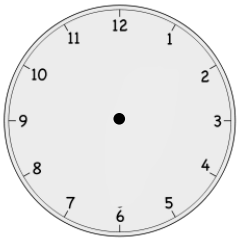

b. 8:30

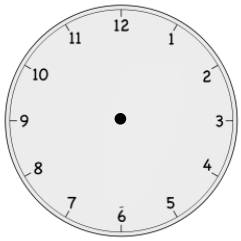

c. 11:00

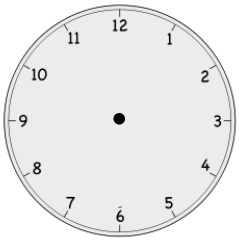

d. 6:00

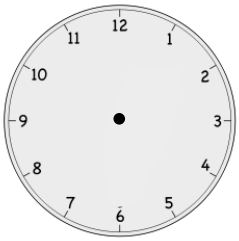

e. 4:30

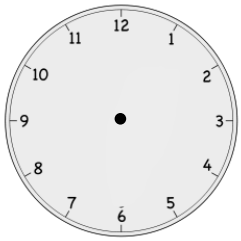

f.

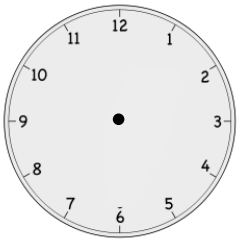

12:30

This work is derived from Eureka Math ™ and licensed by Great Minds. ©2015-Great Minds. eureka math.org
This file derived from G1-M5-TE-1.3.0-06.2015
This work is licensed under a Creative Commons Attribution-NonCommercial-ShareAlike 3.0 Unported License.

Name _____ Date _____

Draw the minute and hour hands on the clocks.

1. 1:30

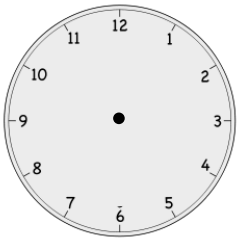

2.

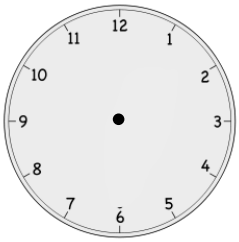

10:00

3. 5:30

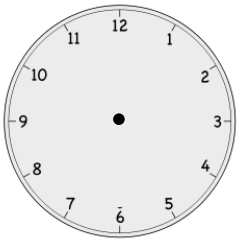

4. 7:30

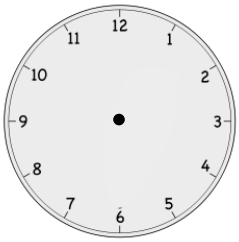

This work is derived from Eureka Math ™ and licensed by Great Minds. ©2015-Great Minds. eureka math.org
This file derived from G1-M5-TE-1.3.0-06.2015
This work is licensed under a Creative Commons Attribution-NonCommercial-ShareAlike 3.0 Unported License.