Name _____ Date _____

Circle the correct clock. Write the times for the other two clocks on the lines.

1. Circle the clock that shows half past 1 o'clock.

a. 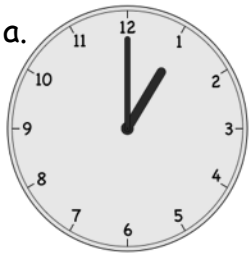
b. 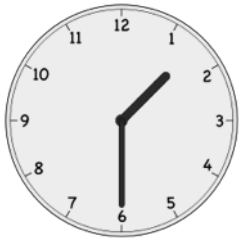
c. 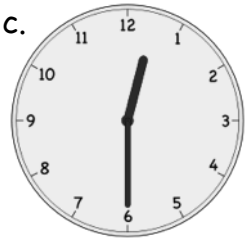

_____

_____

2. Circle the clock that shows 7 o'clock.

a. 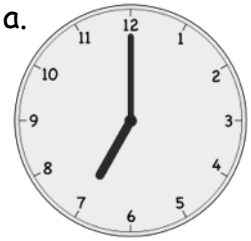
b. 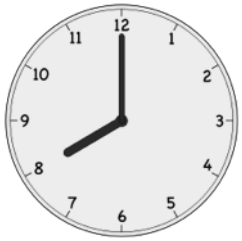
c. 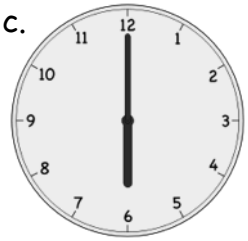

_____

_____

3. Circle the clock that shows half past 10 o'clock.

a. 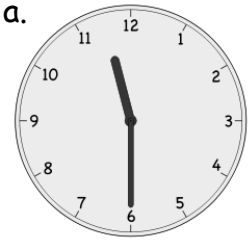
b. 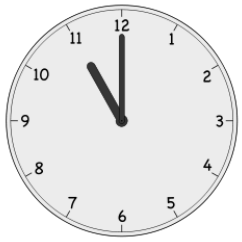
c. 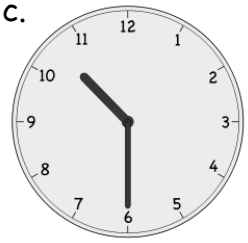

_____

_____

4. What time is it? Write the times on the lines.

a. 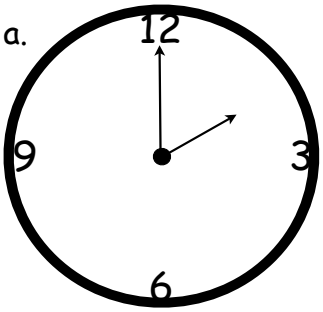

_____ : _____

b. 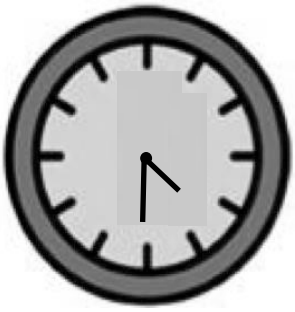

_____ : _____

c. 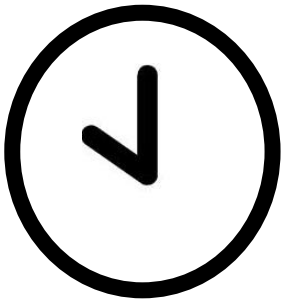

_____ : _____

This work is derived from Eureka Math ™ and licensed by Great Minds. ©2015-Great Minds. eureka math.org
This file derived from G1-M5-TE-1.3.0-06.2015
This work is licensed under a Creative Commons Attribution-NonCommercial-ShareAlike 3.0 Unported License.

5. Draw the minute and hour hands on the clocks.

a. 1:00

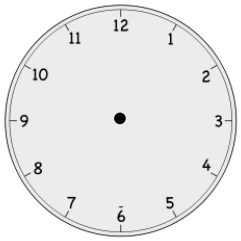

b. 1:30

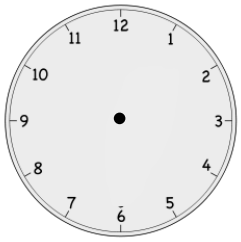

c. 2:00

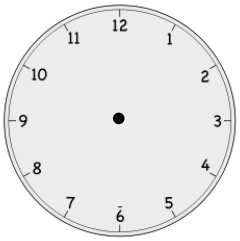

d. 6:30

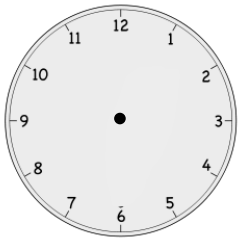

e. 7:30

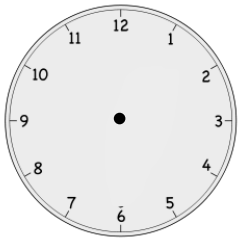

f. 8:30

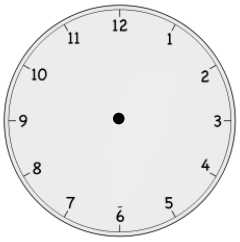

g.

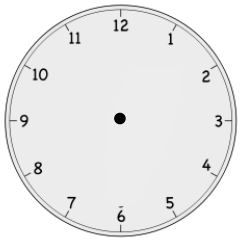

10:00

h.

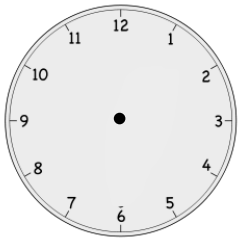

11:00

i. 12:00

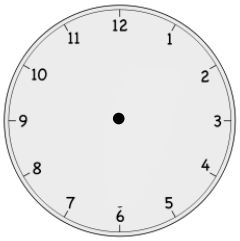

j. 9:30

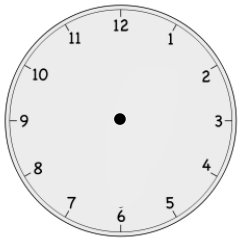

k. 3:00

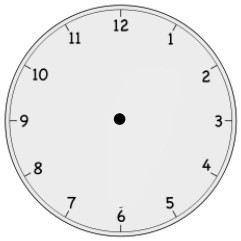

l. 5:30

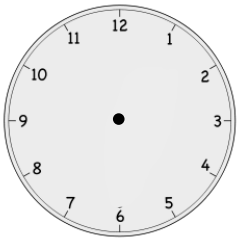

This work is derived from Eureka Math ™ and licensed by Great Minds. ©2015-Great Minds. eureka math.org
This file derived from G1-M5-TE-1.3.0-06.2015
This work is licensed under a Creative Commons Attribution-NonCommercial-ShareAlike 3.0 Unported License.

Name _____ Date _____

1. Circle the clock(s) that shows half past 3 o'clock.

a. 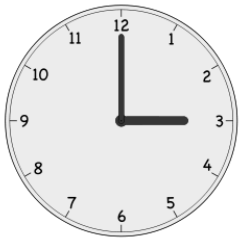

b. 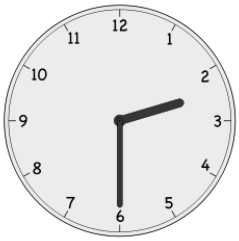

c. 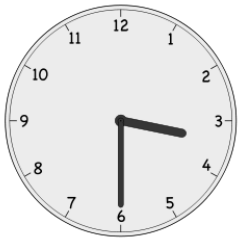

2. Write the time or draw the hands on the clocks.

a. 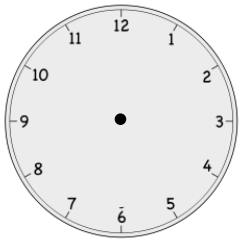

4:30

b. 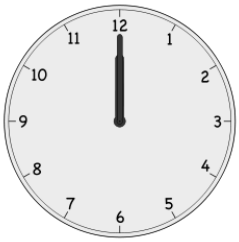

_____

c. 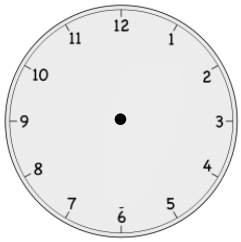

9 o'clock

This work is derived from Eureka Math ™ and licensed by Great Minds. ©2015-Great Minds. eureka math.org
This file derived from G1-M5-TE-1.3.0-06.2015
This work is licensed under a Creative Commons Attribution-NonCommercial-ShareAlike 3.0 Unported License.